Name: _____ Date: _____

# WHAT'S THE MISSING PART?

Look at the number in the top of each block. Then look at how many are in the left side. How many more are needed to make the whole number? Fill in the missing part.

**8**

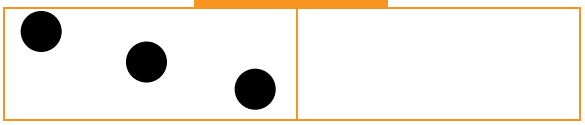

**5**

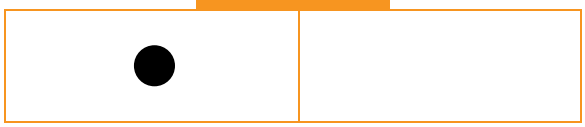

**9**

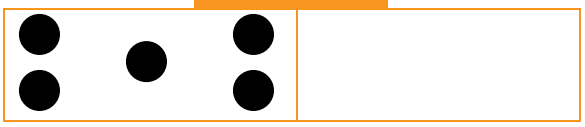

**7**

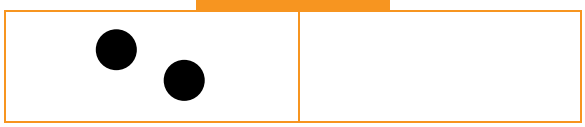

**6**

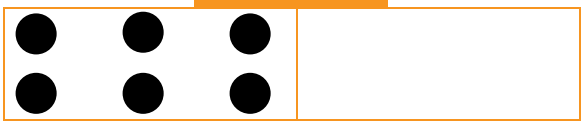

**3**

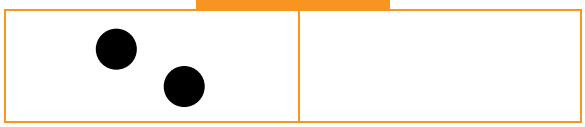

**4**

| | |
|---|---|
| 2 | |

**9**

| | |
|---|---|
| 4 | |

**10**

| | |
|---|---|
| 5 | |

**12**

| | |
|---|---|
| 7 | |