Name: _____ Date: _____

WHAT'S THE COUNT?

Count the number of birds in each set and circle the proper numeral.

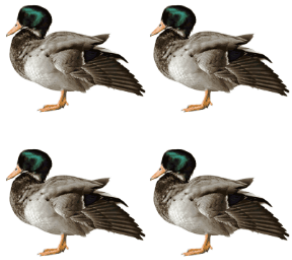

3 4 5

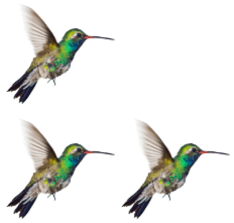

2 3 4

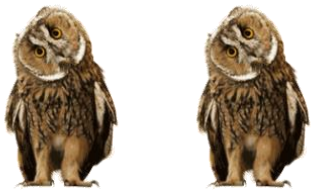

2 3 4

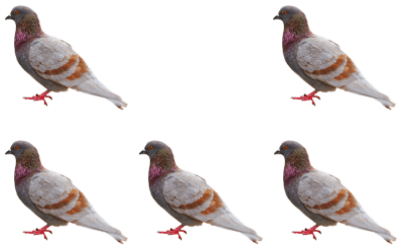

3 4 5