Name: _____ Date: _____

# WHAT'S THE COUNT?

Count the number of birds in each set and circle the proper numeral.

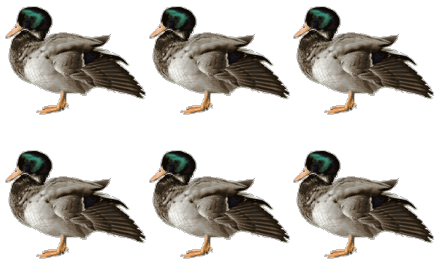

9 7 6

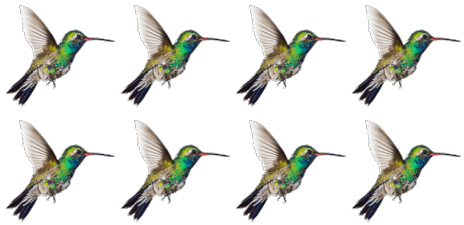

3 8 5

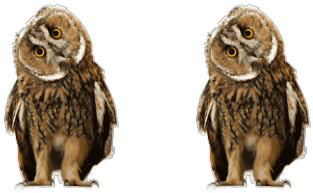

1 2 3

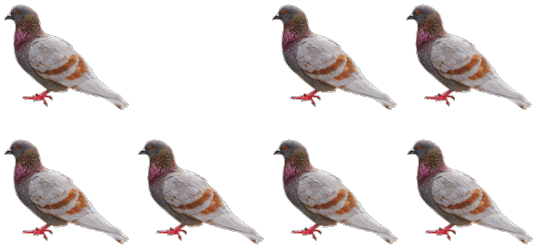

4 8 7