Name: _____ Date: _____

Compare Numbers

Write whether the images and numbers on the right are greater than (>), less than (<) or equal to (=) the images and numbers on the left.

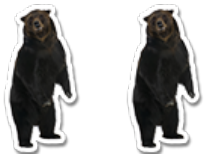	is less than	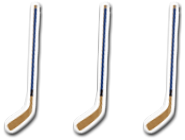
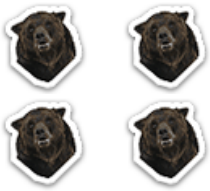	is	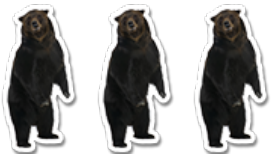
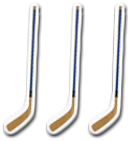	is	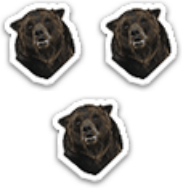
5	is	7
9	is	6

Use the correct symbol < , > or = in between the images and numbers.

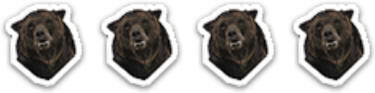	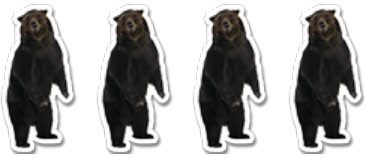
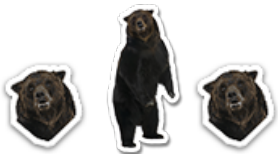	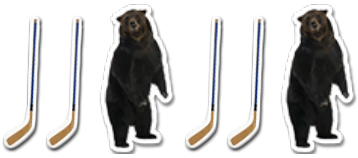
9	6
12	21
27	29